AP® Calculus BC
2005 Free-Response Questions

The College Board: Connecting Students to College Success

The College Board is a not-for-profit membership association whose mission is to connect students to college success and opportunity. Founded in 1900, the association is composed of more than 4,700 schools, colleges, universities, and other educational organizations. Each year, the College Board serves over three and a half million students and their parents, 23,000 high schools, and 3,500 colleges through major programs and services in college admissions, guidance, assessment, financial aid, enrollment, and teaching and learning. Among its best-known programs are the SAT®, the PSAT/NMSQT®, and the Advanced Placement Program® (AP®). The College Board is committed to the principles of excellence and equity, and that commitment is embodied in all of its programs, services, activities, and concerns.

Copyright © 2005 by College Board. All rights reserved. College Board, AP Central, APCD, Advanced Placement Program, AP, AP Vertical Teams, Pre-AP, SAT, and the acorn logo are registered trademarks of the College Entrance Examination Board. Admitted Class Evaluation Service, CollegeEd, Connect to college success, MyRoad, SAT Professional Development, SAT Readiness Program, and Setting the Cornerstones are trademarks owned by the College Entrance Examination Board. PSAT/NMSQT is a registered trademark of the College Entrance Examination Board and National Merit Scholarship Corporation. Other products and services may be trademarks of their respective owners. Permission to use copyrighted College Board materials may be requested online at: http://www.collegeboard.com/inquiry/cbpermit.html.

Visit the College Board on the Web: www.collegeboard.com.
AP Central is the official online home for the AP Program and Pre-AP: apcentral.collegeboard.com.

CALCULUS BC
SECTION II, Part A
Time—45 minutes
Number of problems—3

A graphing calculator is required for some problems or parts of problems.

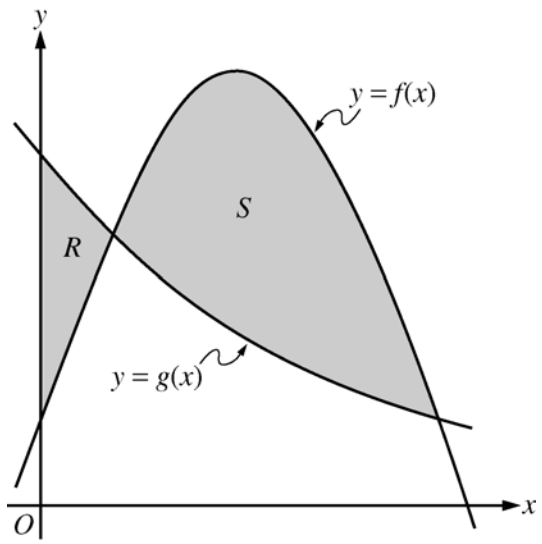

1. Let f and g be the functions given by $f(x) = \frac{1}{4} + \sin(\pi x)$ and $g(x) = 4^{-x}$. Let R be the shaded region in the first quadrant enclosed by the y-axis and the graphs of f and g, and let S be the shaded region in the first quadrant enclosed by the graphs of f and g, as shown in the figure above.
   (a) Find the area of R.
   (b) Find the area of S.
   (c) Find the volume of the solid generated when S is revolved about the horizontal line $y = -1$.

WRITE ALL WORK IN THE TEST BOOKLET.

Copyright © 2005 by College Entrance Examination Board. All rights reserved.
Visit apcentral.collegeboard.com (for AP professionals) and www.collegeboard.com/apstudents (for AP students and parents).

GO ON TO THE NEXT PAGE.

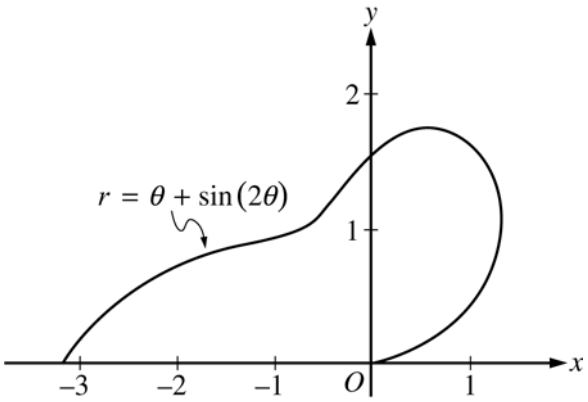

2. The curve above is drawn in the xy-plane and is described by the equation in polar coordinates $r = \theta + \sin(2\theta)$ for $0 \le \theta \le \pi$, where r is measured in meters and θ is measured in radians. The derivative of r with respect to θ is given by $\frac{dr}{d\theta} = 1 + 2\cos(2\theta)$.

   (a) Find the area bounded by the curve and the x-axis.

   (b) Find the angle θ that corresponds to the point on the curve with x-coordinate -2.

   (c) For $\frac{\pi}{3} < \theta < \frac{2\pi}{3}$, $\frac{dr}{d\theta}$ is negative. What does this fact say about r? What does this fact say about the curve?

   (d) Find the value of θ in the interval $0 \le \theta \le \frac{\pi}{2}$ that corresponds to the point on the curve in the first quadrant with greatest distance from the origin. Justify your answer.

WRITE ALL WORK IN THE TEST BOOKLET.

Copyright © 2005 by College Entrance Examination Board. All rights reserved.
Visit apcentral.collegeboard.com (for AP professionals) and www.collegeboard.com/apstudents (for AP students and parents).

GO ON TO THE NEXT PAGE.

Distance x (cm)	0	1	5	6	8
Temperature $T(x)$ (°C)	100	93	70	62	55

3. A metal wire of length 8 centimeters (cm) is heated at one end. The table above gives selected values of the temperature $T(x)$, in degrees Celsius (°C), of the wire x cm from the heated end. The function T is decreasing and twice differentiable.

   (a) Estimate $T'(7)$. Show the work that leads to your answer. Indicate units of measure.

   (b) Write an integral expression in terms of $T(x)$ for the average temperature of the wire. Estimate the average temperature of the wire using a trapezoidal sum with the four subintervals indicated by the data in the table. Indicate units of measure.

   (c) Find $\int_0^8 T'(x)\,dx$, and indicate units of measure. Explain the meaning of $\int_0^8 T'(x)\,dx$ in terms of the temperature of the wire.

   (d) Are the data in the table consistent with the assertion that $T''(x) > 0$ for every x in the interval $0 < x < 8$? Explain your answer.

WRITE ALL WORK IN THE TEST BOOKLET.

END OF PART A OF SECTION II

Copyright © 2005 by College Entrance Examination Board. All rights reserved.
Visit apcentral.collegeboard.com (for AP professionals) and www.collegeboard.com/apstudents (for AP students and parents).

CALCULUS BC
SECTION II, Part B
Time—45 minutes
Number of problems—3

No calculator is allowed for these problems.

---

4. Consider the differential equation $\frac{dy}{dx} = 2x - y$.

(a)

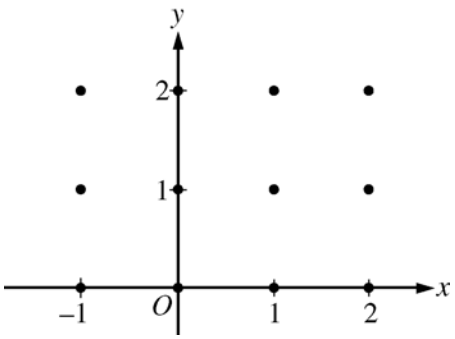

On the axes provided, sketch a slope field for the given differential equation at the twelve points indicated, and sketch the solution curve that passes through the point $(0, 1)$.

(**Note: Use the axes provided in the pink test booklet.**)

(b) The solution curve that passes through the point $(0, 1)$ has a local minimum at $x = \ln\left(\frac{3}{2}\right)$. What is the y-coordinate of this local minimum?

(c) Let $y = f(x)$ be the particular solution to the given differential equation with the initial condition $f(0) = 1$. Use Euler's method, starting at $x = 0$ with two steps of equal size, to approximate $f(-0.4)$. Show the work that leads to your answer.

(d) Find $\frac{d^2y}{dx^2}$ in terms of x and y. Determine whether the approximation found in part (c) is less than or greater than $f(-0.4)$. Explain your reasoning.

WRITE ALL WORK IN THE TEST BOOKLET.

Copyright © 2005 by College Entrance Examination Board. All rights reserved.
Visit apcentral.collegeboard.com (for AP professionals) and www.collegeboard.com/apstudents (for AP students and parents).

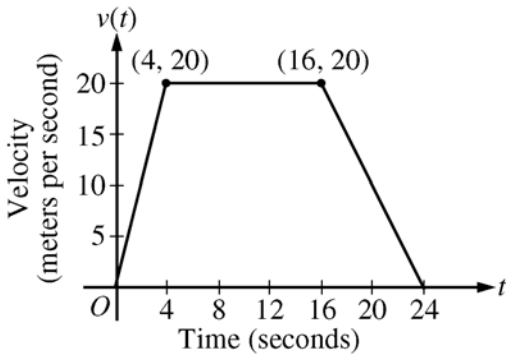

5. A car is traveling on a straight road. For $0 \le t \le 24$ seconds, the car's velocity $v(t)$, in meters per second, is modeled by the piecewise-linear function defined by the graph above.

   (a) Find $\int_0^{24} v(t)\,dt$. Using correct units, explain the meaning of $\int_0^{24} v(t)\,dt$.

   (b) For each of $v'(4)$ and $v'(20)$, find the value or explain why it does not exist. Indicate units of measure.

   (c) Let $a(t)$ be the car's acceleration at time t, in meters per second per second. For $0 < t < 24$, write a piecewise-defined function for $a(t)$.

   (d) Find the average rate of change of v over the interval $8 \le t \le 20$. Does the Mean Value Theorem guarantee a value of c, for $8 < c < 20$, such that $v'(c)$ is equal to this average rate of change? Why or why not?

---

6. Let f be a function with derivatives of all orders and for which $f(2) = 7$. When n is odd, the nth derivative of f at $x = 2$ is 0. When n is even and $n \ge 2$, the nth derivative of f at $x = 2$ is given by $f^{(n)}(2) = \dfrac{(n-1)!}{3^n}$.

   (a) Write the sixth-degree Taylor polynomial for f about $x = 2$.

   (b) In the Taylor series for f about $x = 2$, what is the coefficient of $(x-2)^{2n}$ for $n \ge 1$?

   (c) Find the interval of convergence of the Taylor series for f about $x = 2$. Show the work that leads to your answer.

WRITE ALL WORK IN THE TEST BOOKLET.

END OF EXAM

Copyright © 2005 by College Entrance Examination Board. All rights reserved.
Visit apcentral.collegeboard.com (for AP professionals) and www.collegeboard.com/apstudents (for AP students and parents).